Solutions

8/15 Homework, due tomorrow

1) Name each line in two different ways.

2.

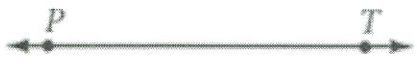

$\overleftrightarrow{PT}$ $\overleftrightarrow{TP}$

3.

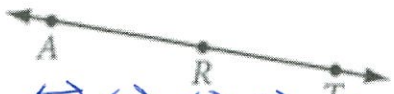

possible answers: $\overleftrightarrow{AR}$, $\overleftrightarrow{AT}$, $\overleftrightarrow{RT}$, $\overleftrightarrow{TR}$, $\overleftrightarrow{TA}$, $\overleftrightarrow{RA}$

2)

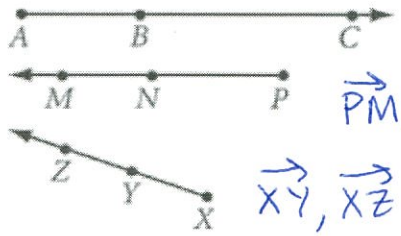

Name each ray in two different ways.

$\overrightarrow{AB}$, $\overrightarrow{AC}$

$\overrightarrow{PM}$, $\overrightarrow{PN}$

$\overrightarrow{XY}$, $\overrightarrow{XZ}$

3) Name each line segment.

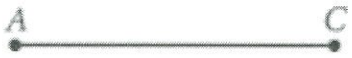

$\overline{AC}$ or $\overline{CA}$

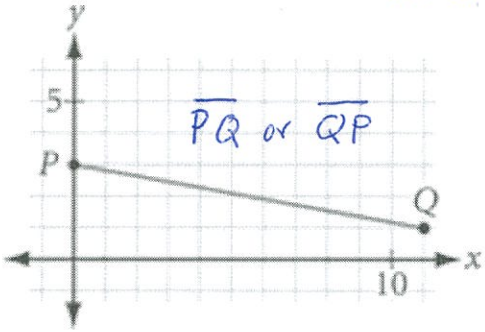

$\overline{PQ}$ or $\overline{QP}$

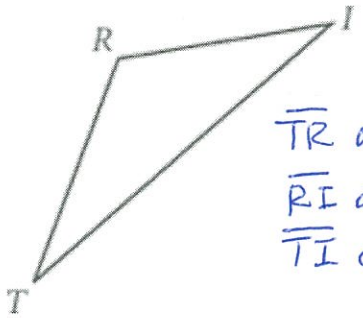

$\overline{TR}$ or $\overline{RT}$

$\overline{RI}$ or $\overline{IR}$

$\overline{TI}$ or $\overline{IT}$

4a)

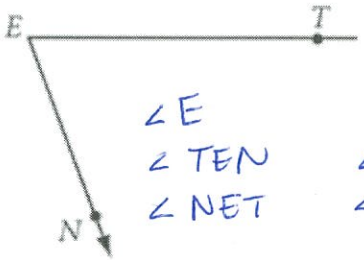

Name each angle in three different ways.

$\angle E$

$\angle TEN$

$\angle NET$

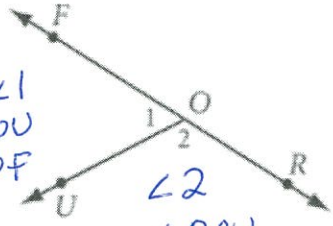

$\angle 1$

$\angle FOU$

$\angle UOF$

$\angle 2$

$\angle ROU$

$\angle UOR$

4b) Draw and label each angle.

right angle $\angle TAN$

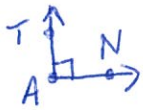

obtuse angle $\angle BIG$

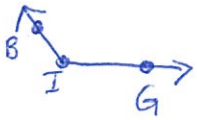

acute angle $\angle SML$

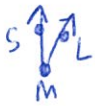

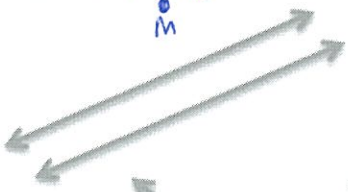

5) Parallel lines are lines that never intersect.

6)

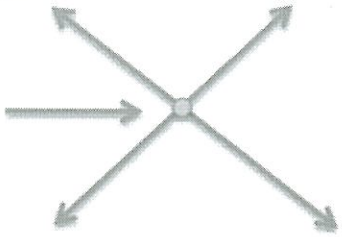

When two lines intersect, they intersect at a point.

only one point

7)

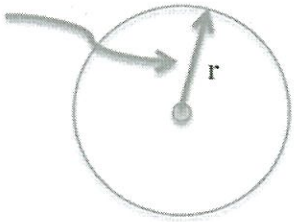

A circle is a continuous set of points all equal distance from a center point. This distance is called the radius.